Diatonic Modes

Name: _____

Write the following scales using accidentals (no key signatures), ascending only:

1.

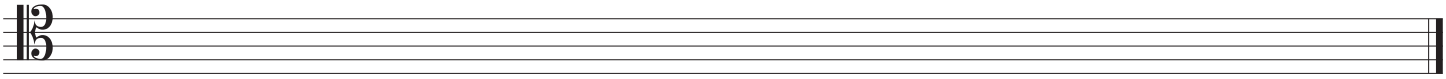

A Lydian

2.

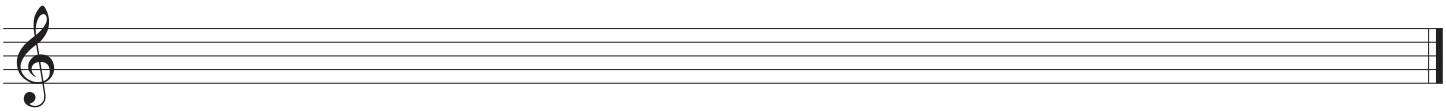

Ab Ionian

3.

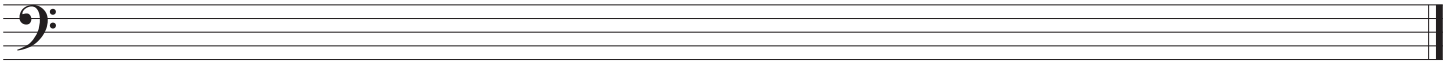

C Dorian

4.

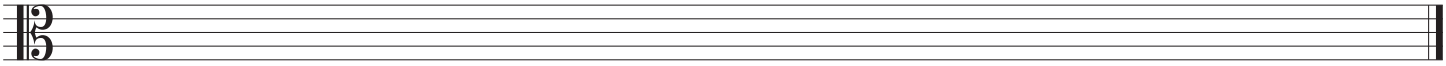

G Locrian

5.

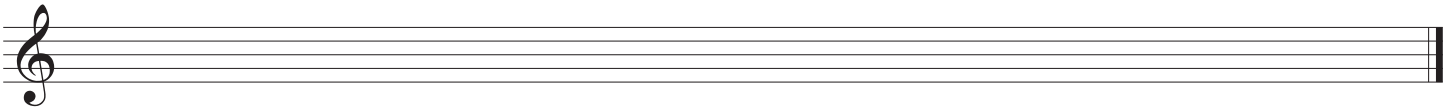

E Aeolian

6.

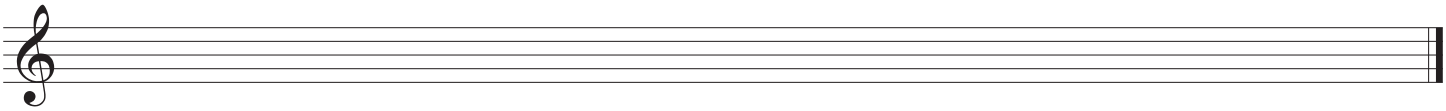

D Phrygian

7.

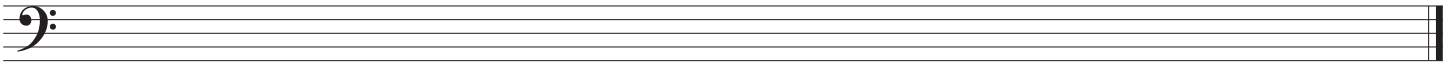

Eb Dorian

8.

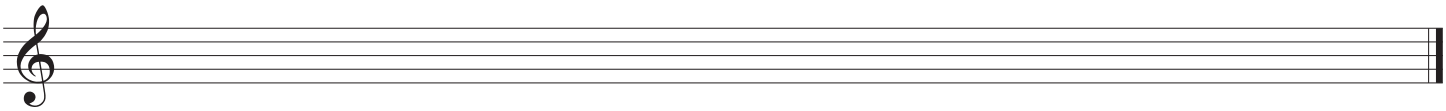

B Mixolydian

Kyle Gullings. © 2020. CC BY–SA 4.0. Open Music Theory.