The Piano Keyboard and the Grand Staff

Name: _____

PART 1: White Keys on the Piano Keyboard

Directions: Write letter names on the white keys of the piano keyboards. Notice that the pattern of black keys changes between examples.

A.

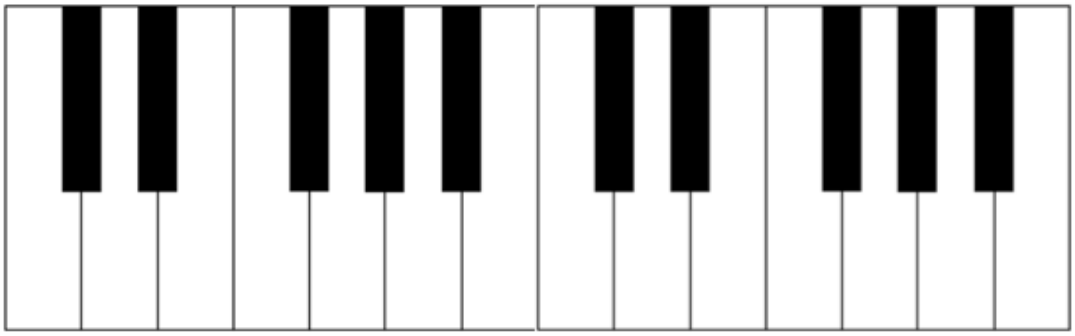

B.

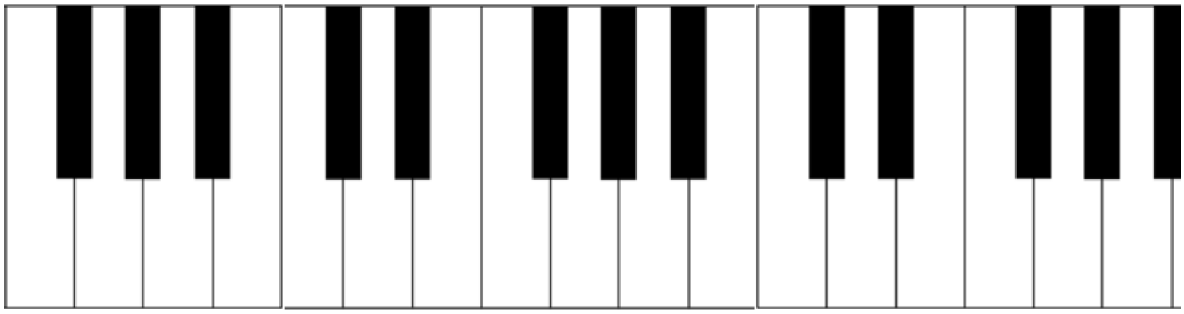

C.

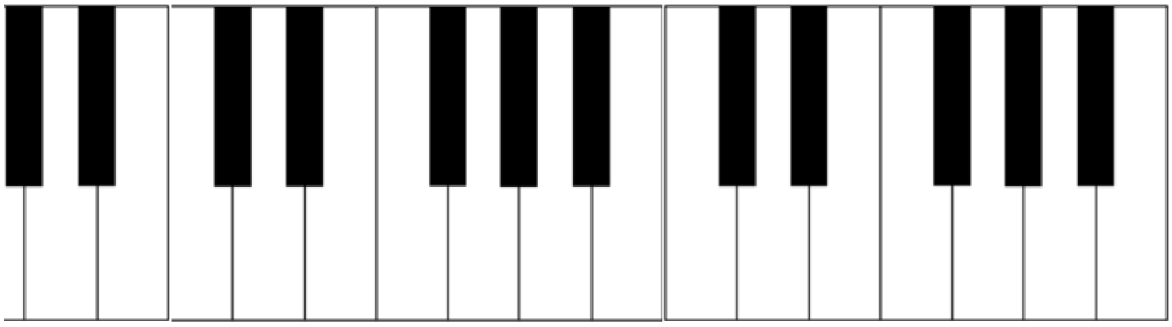

Chelsey Hamm. © 2019. CC BY–SA 4.0. Open Music Theory.

PART 2: The Grand Staff and the Piano Keyboard

Directions: Write the numbers of the notes found on the grand staves onto the white keys of the piano keyboards. Number one has been done in each example.

A.

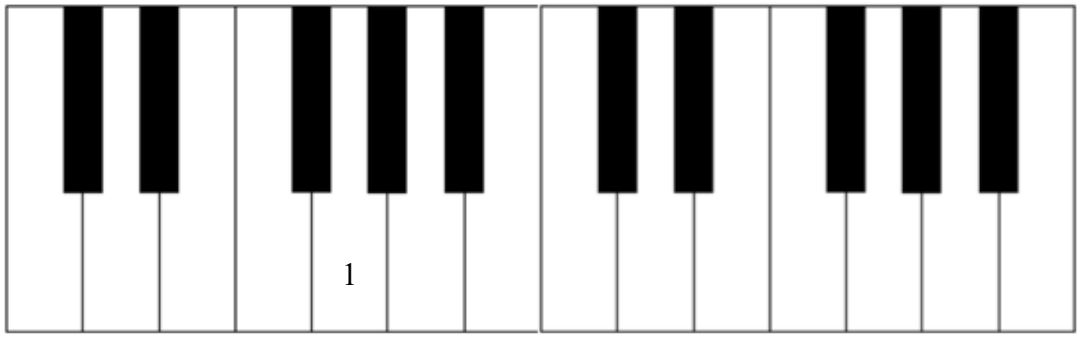

1. 2. 3. 4. 5. 6. 7. 8. 9. 10.

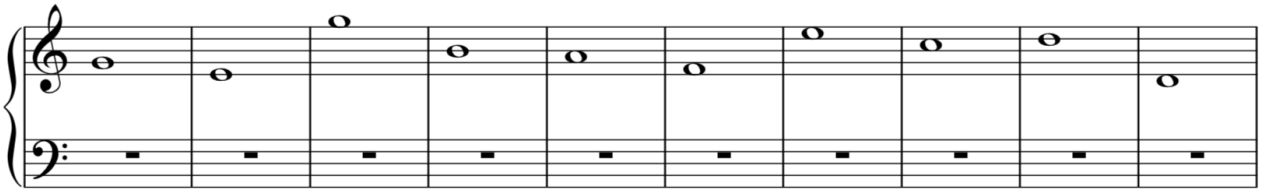

B.

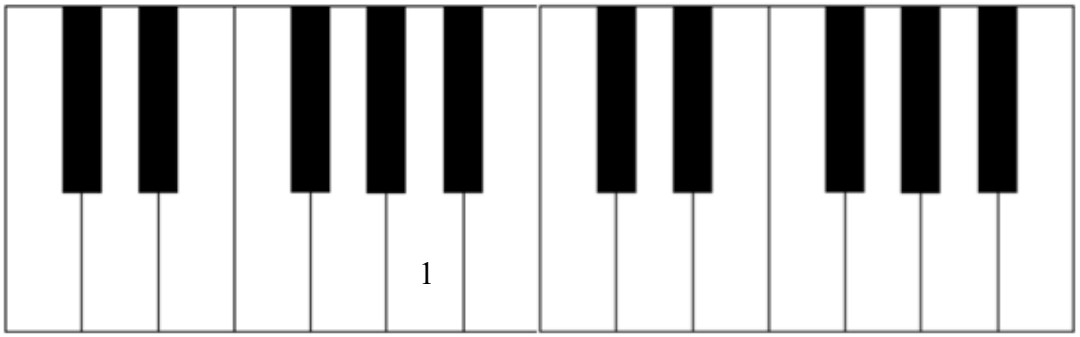

1. 2. 3. 4. 5. 6. 7. 8. 9. 10.

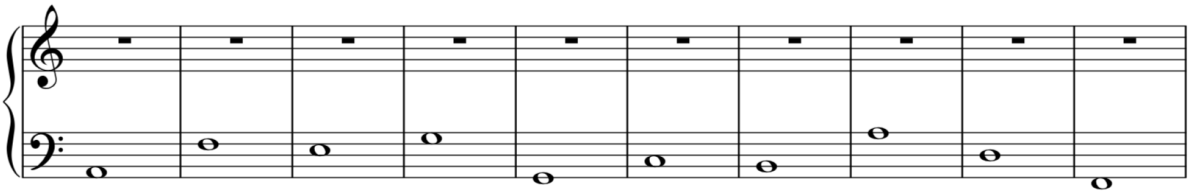

Chelsey Hamm. © 2019. CC BY–SA 4.0. Open Music Theory.