Introduction to Harmony, Cadences, and Phrase Endings

no four-part writing

Name: _____

PART 1: Cadences in major

For each example below:

1. Identify the **major** key below the key signature.
2. Using only I and V chords, write Roman numerals below the staff to produce the requested cadence.
3. Notate the chords indicated by the Roman numerals on the staff.

The first example is completed for you.

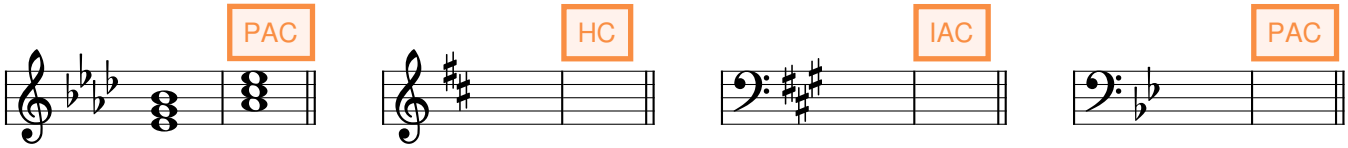

Key: A♭ ___ V ___ I ___ Key: ____ ___ ___ Key: ____ ___ ___ Key: ____ ___ ___

PART 2: Cadences in minor

For each example below:

1. Identify the **minor** key below the key signature.
2. Using only I and V chords, write Roman numerals below the staff to produce the requested cadence.
3. Notate the chords indicated by the Roman numerals on the staff.

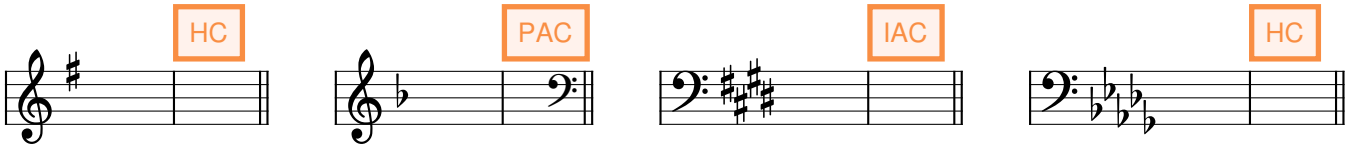

Key: ____ ___ ___ Key: ____ ___ ___ Key: ____ ___ ___ Key: ____ ___ ___

John Peterson and Megan Lavengood. © 2023. CC BY–SA 4.0. Open Music Theory.

PART 3: Analyzing cadences

For each of the following excerpts, identify all cadences by labeling the cadence type directly above the final chord of the cadence. The first cadence has been labeled for you as an example.

Francis Johnson, "Ford," No. 7 from A New Collection of Cotillions*, mm. 1–8*

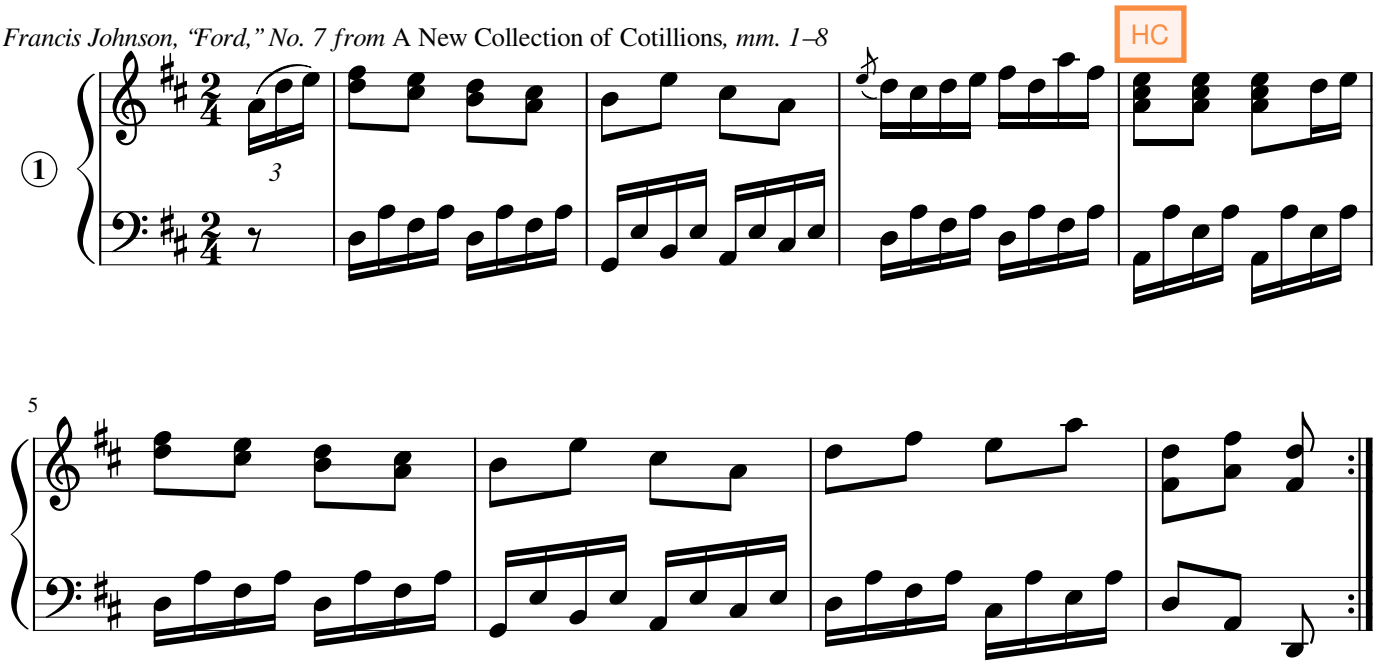

Francis Johnson, "Ford," No. 7 from A New Collection of Cotillions*, mm. 18–26*

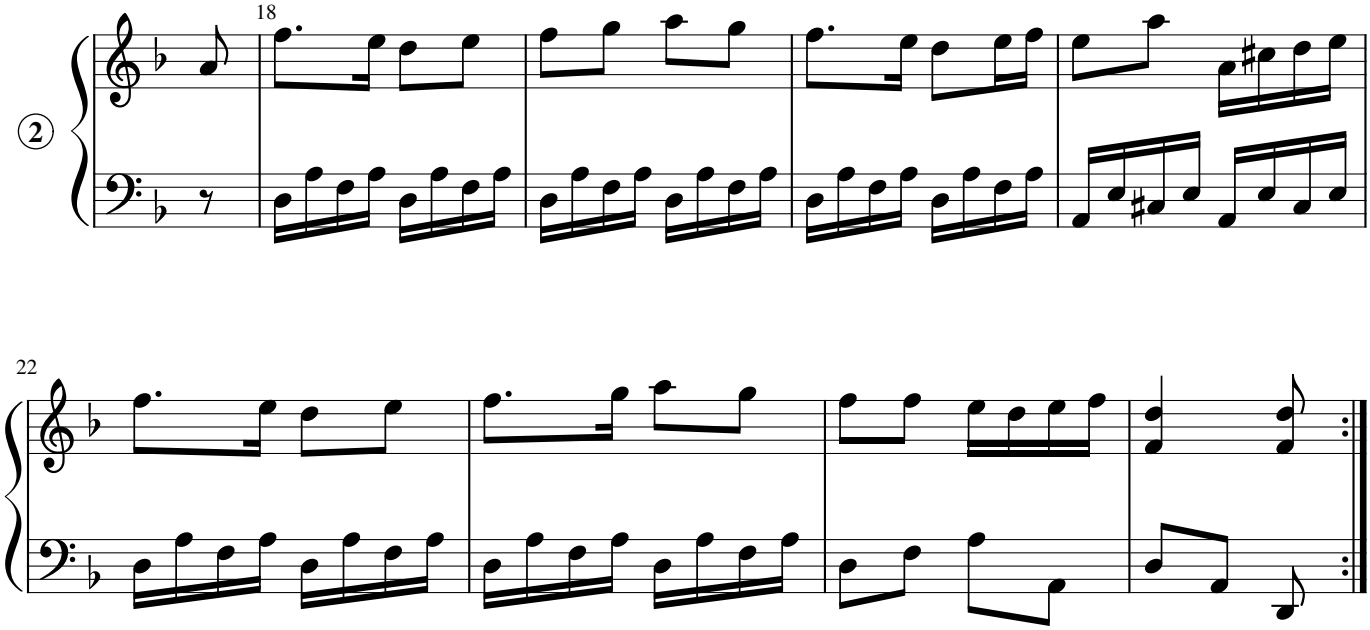

John Peterson and Megan Lavengood. © 2023. CC BY–SA 4.0. Open Music Theory.

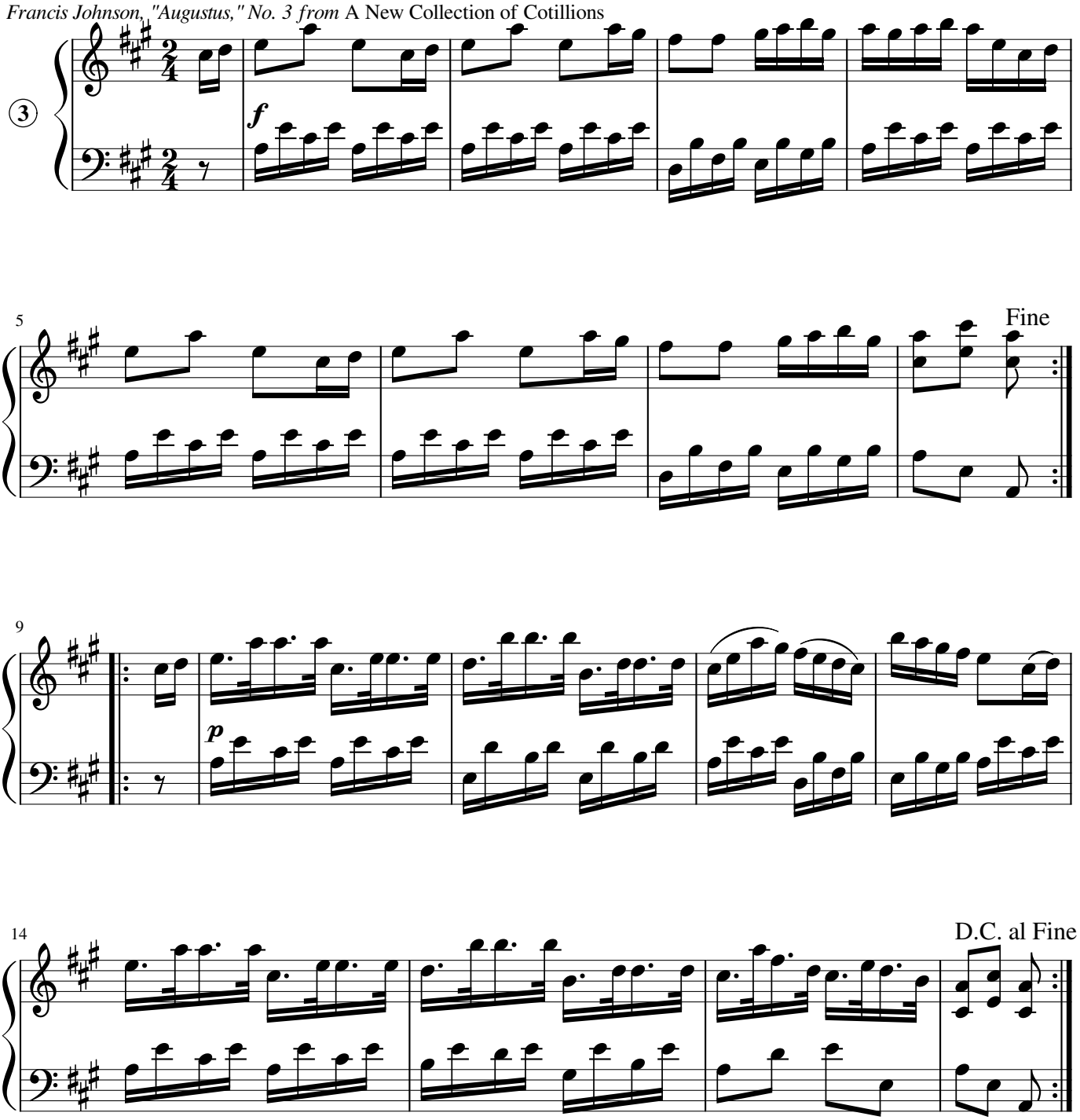

Francis Johnson, "Augustus," No. 3 from A New Collection of Cotillions

John Peterson and Megan Lavengood. © 2023. CC BY–SA 4.0. Open Music Theory.