Major Key Signatures B

Name: _____

PART 1: Identifying key signatures

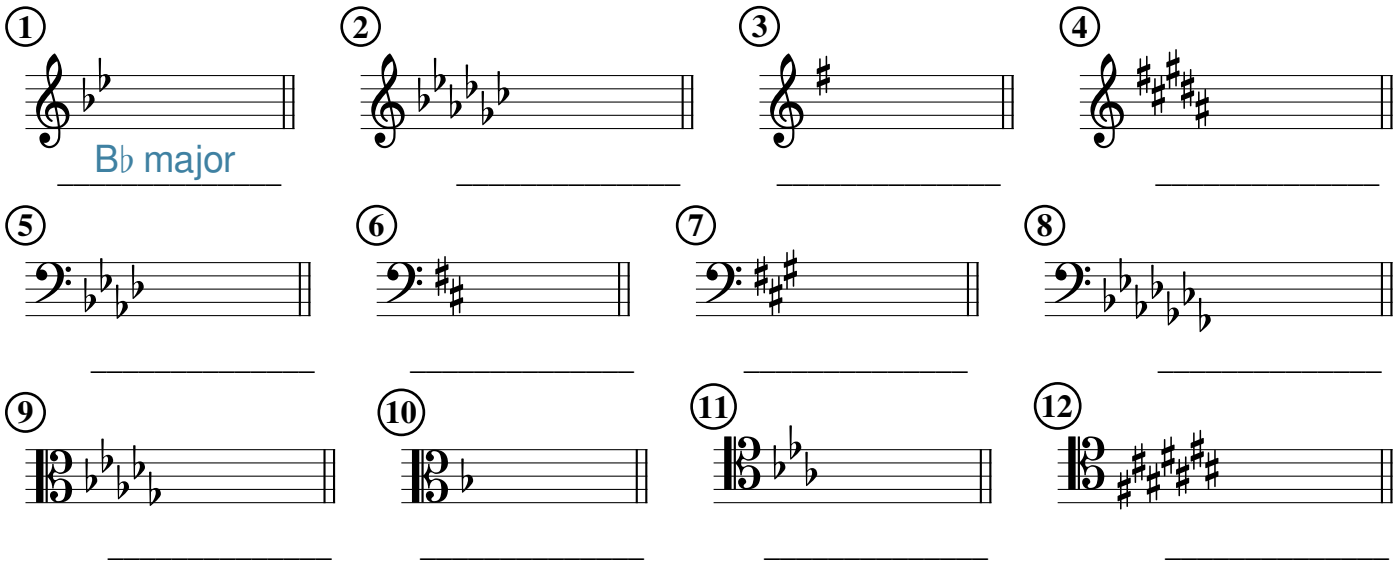

Identify the following major key signatures. The first exercise is completed for you as an example.

PART 2: Writing key signatures

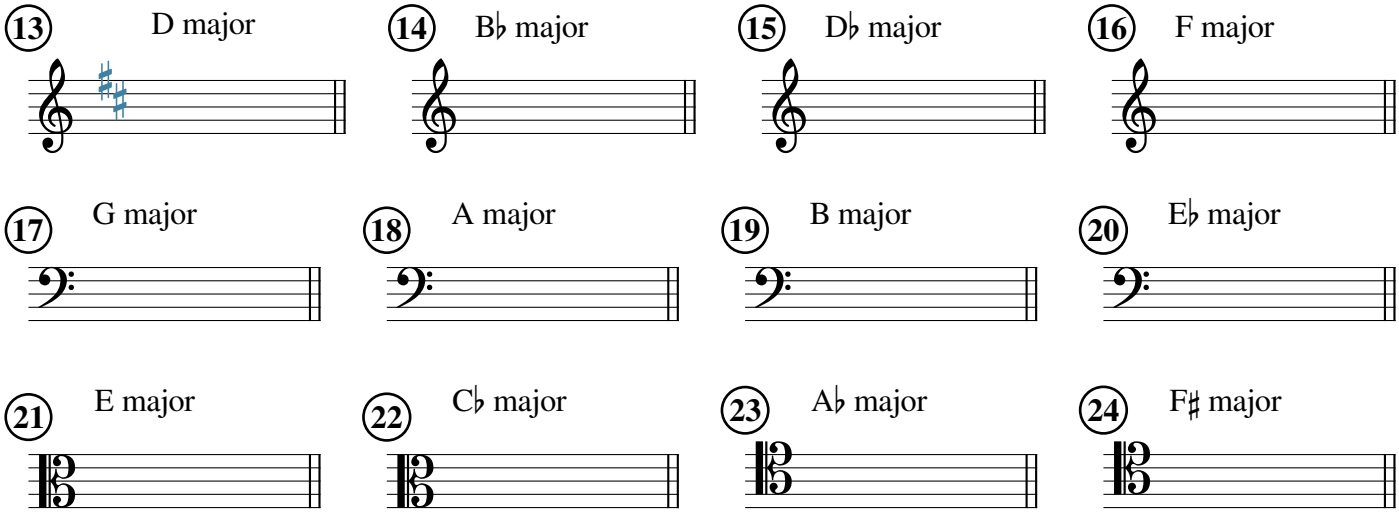

- Write the following major key signatures.
- Be sure to use the appropriate order and octave placement of sharps/flats, paying attention to clef.

The first exercise is completed for you as an example.

Kyle Gullings and Megan Lavengood. © 2025 CC BY-SA 4.0. Open Music Theory.

PART 3:

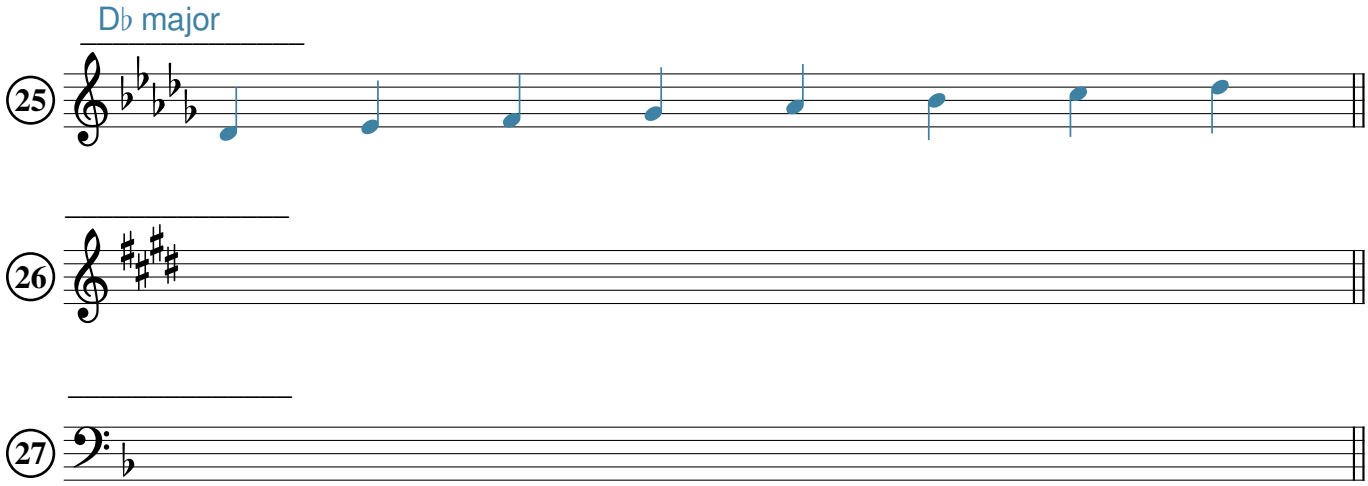

Writing scales with key signatures

• Given a key signature, notate the corresponding major scale.
• Write the name of the scale in the blank.
The first exercise is completed for you as an example.

PART 4:

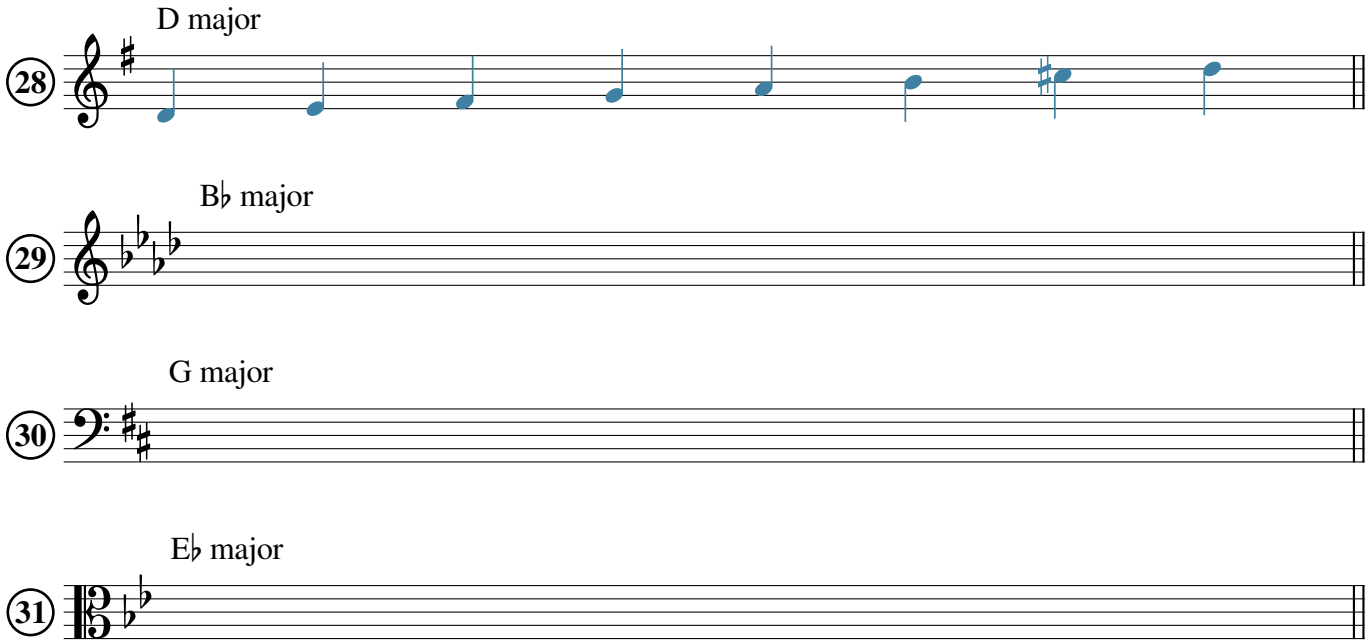

Writing scales in a mismatched key context

Below, you are deliberately given a key signature that **does not** match the requested scale.
• Notate the requested scale on the staff.
• Apply the necessary accidentals.
The first exercise is completed for you as an example.

Kyle Gullings and Megan Lavengood. © 2025 CC BY-SA 4.0. Open Music Theory.