Minor Key Signatures A

Name: _____

PART 1: Identifying key signatures

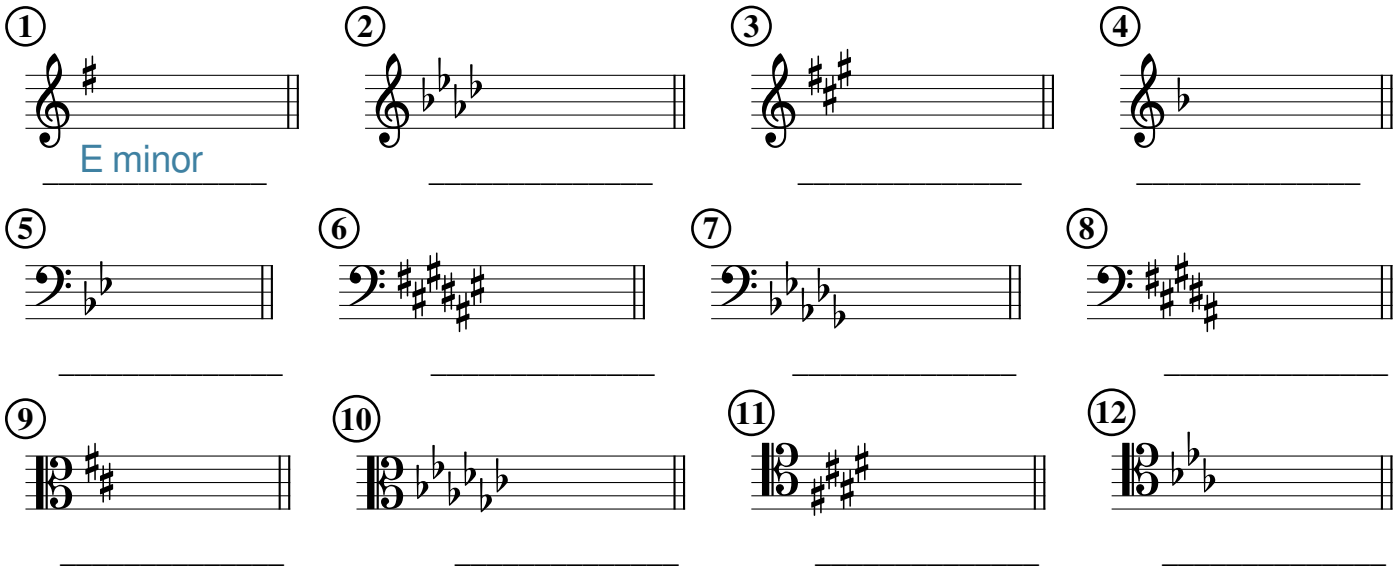

Identify the following minor key signatures. The first exercise is completed for you as an example.

PART 2: Writing key signatures

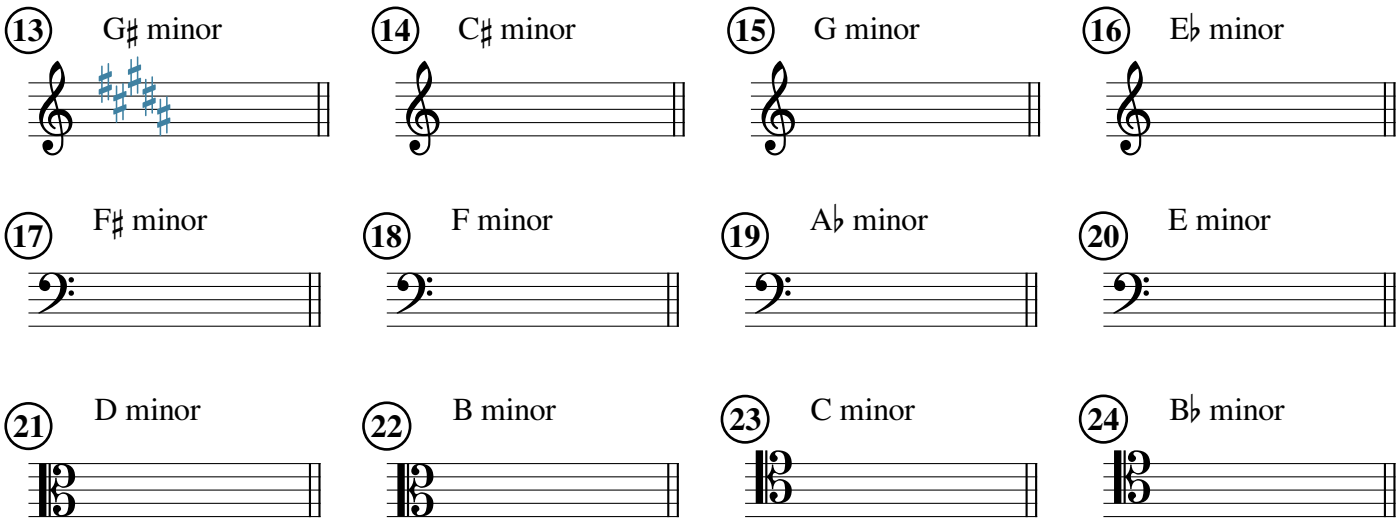

- Write the following minor key signatures.
- Be sure to use the appropriate order and octave placement of sharps/flats, paying attention to clef.

The first exercise is completed for you as an example.

Kyle Gullings and Megan Lavengood. © 2025 CC BY-SA 4.0. Open Music Theory.

PART 3: Writing scales with key signatures

• Given a key signature, notate the requested minor scale, ascending only.
• Be sure to apply appropriate accidentals for melodic and harmonic minor scales.
The first exercise is completed for you as an example.

25 B♭ harmonic minor

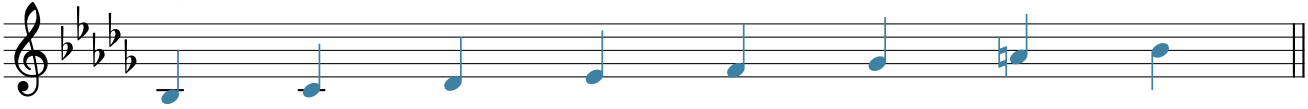

26 E melodic minor

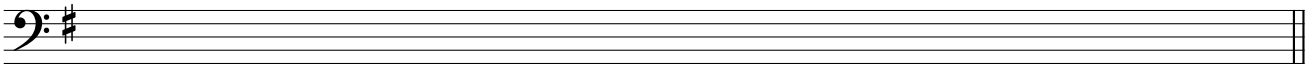

27 G melodic minor

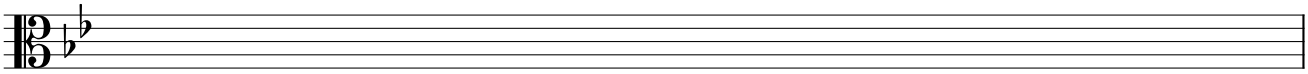

28 F♯ harmonic minor

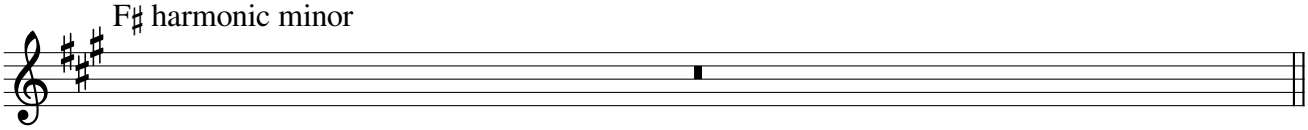

PART 4: Writing scales in a mismatched key context

Below, you are **deliberately** given a key signature that **does not** match the requested scale.
• Notate the requested scale on the staff.
• Apply the necessary accidentals, taking into account both the key signature and any raised notes in the scale.
The first exercise is completed for you as an example.

29 D melodic minor

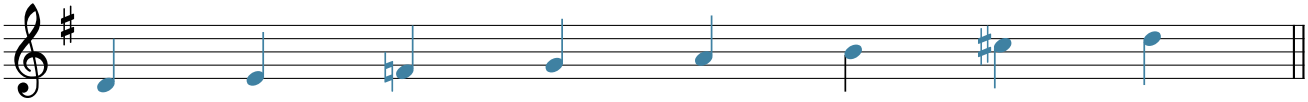

30 B natural minor

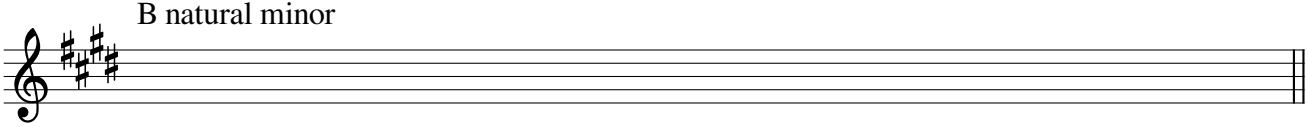

31 G harmonic minor

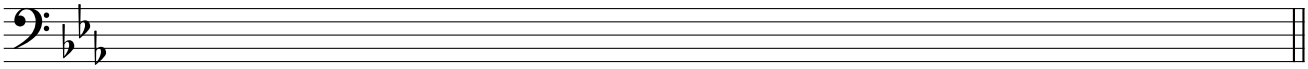

Kyle Gullings and Megan Lavengood. © 2025 CC BY-SA 4.0. Open Music Theory.