Diatonic Modes B

Treble and Bass Clef

Name: _____

PART 1: Writing modal scales

Write the following scales using accidentals (no key signatures), ascending only.

1.

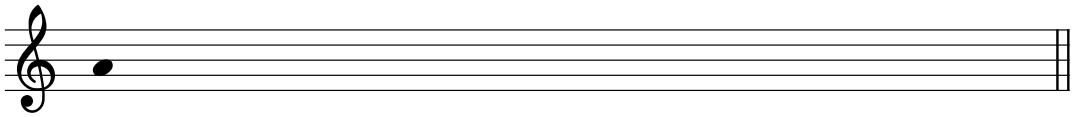

A lydian

2.

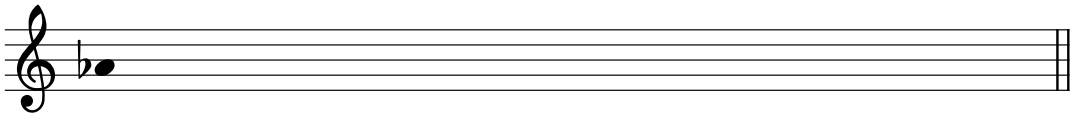

A♭ ionian

3.

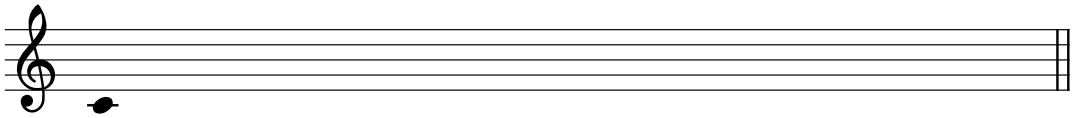

C dorian

4.

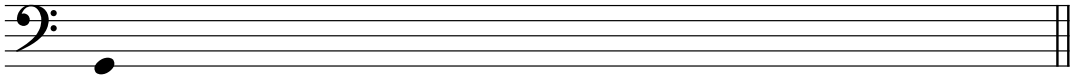

G locrian

5.

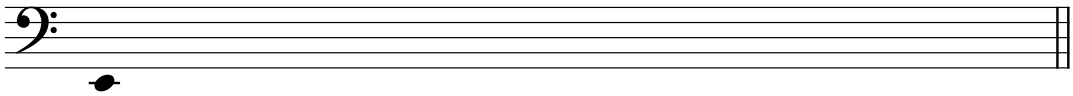

E aeolian

6.

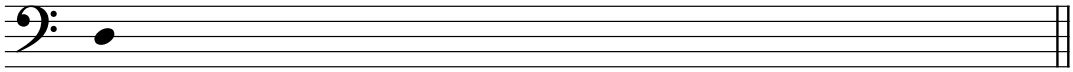

D phrygian

7.

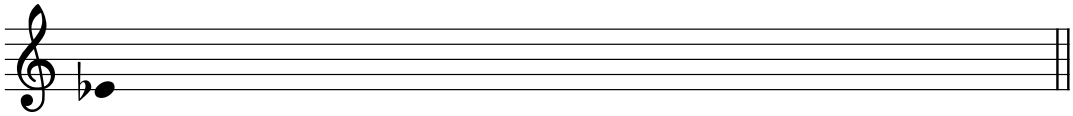

E♭ dorian

8.

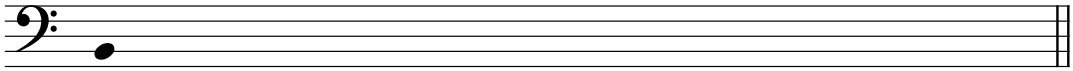

B mixolydian

Kyle Gullings and Megan Lavengood. © 2025 CC BY-SA 4.0. Open Music Theory.

PART 2: Modes in a key signature

Below, you are given a mode and a key signature for its parallel major or minor scale.
Write the requested mode as a scale, ascending only. You will need to add **one accidental** to create the mode.
The first exercise is completed for you as an example.

9.

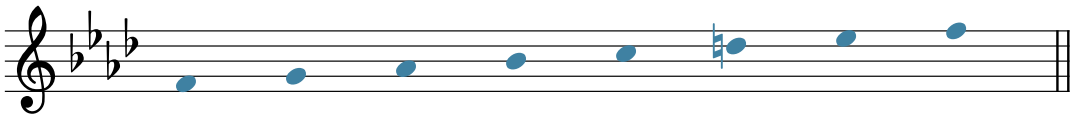

F dorian

10.

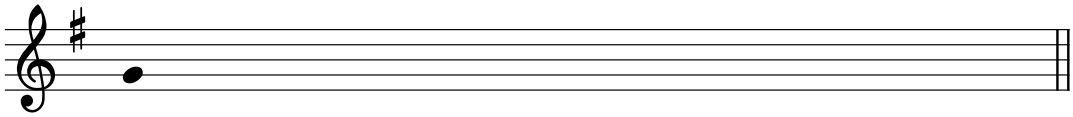

G mixolydian

11.

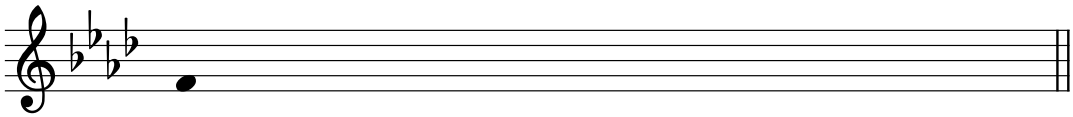

F phrygian

12.

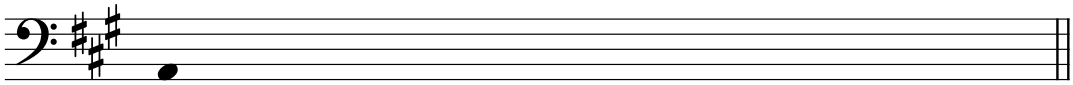

A lydian

13.

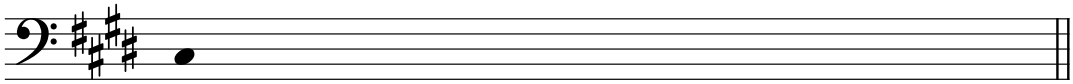

C♯ phrygian

14.

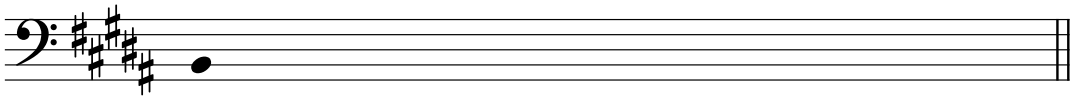

B mixolydian

15.

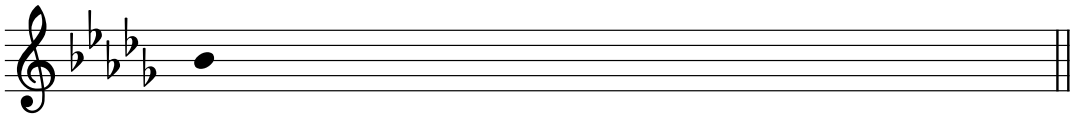

B♭ dorian

16.

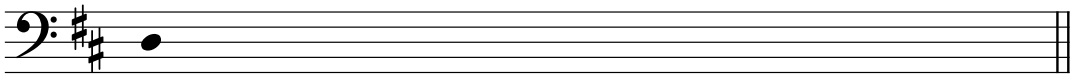

D lydian

Kyle Gullings and Megan Lavengood. © 2025 CC BY-SA 4.0. Open Music Theory.